ARBETSBLAD 59

Likformighet

Du behöver: Miniräknare

I uppgifterna nedan är figurerna likformiga. Beräkna längden av den sträcka som är markerad med *x*.

1

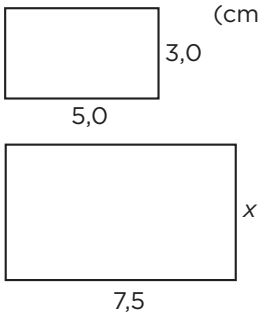

(cm)

2

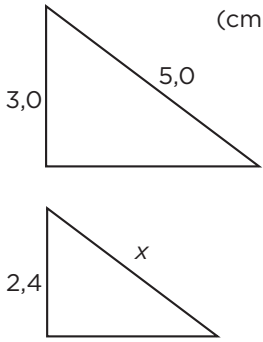

(cm)

3

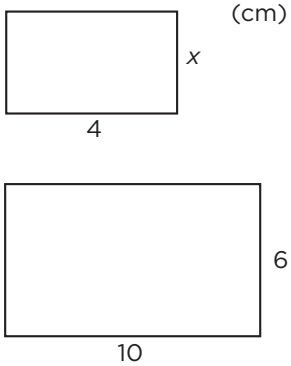

(cm)

4

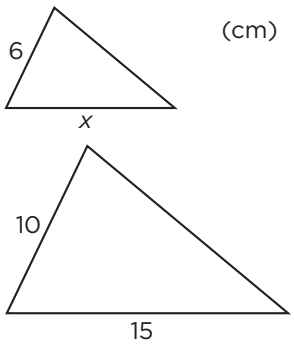

(cm)

ARBETSBLAD 59 – FACIT

Likformighet

1 4,5 cm

2 4 cm

3 2,4 cm

4 9 cm